Risolvi le addizioni

+

AGGIUNGO

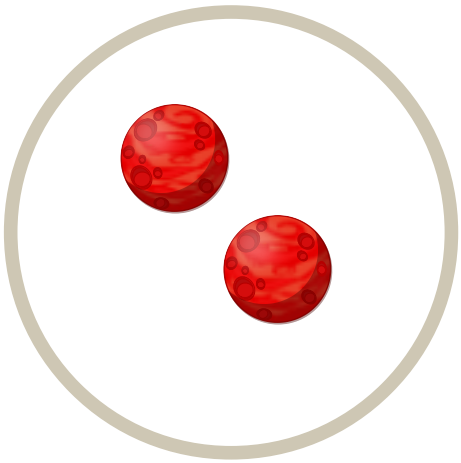

□ + 1 = □

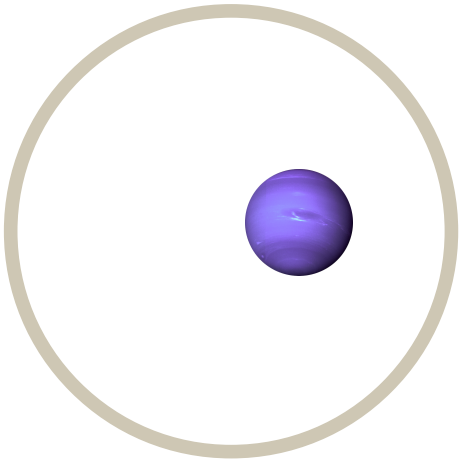

□ + 3 = □

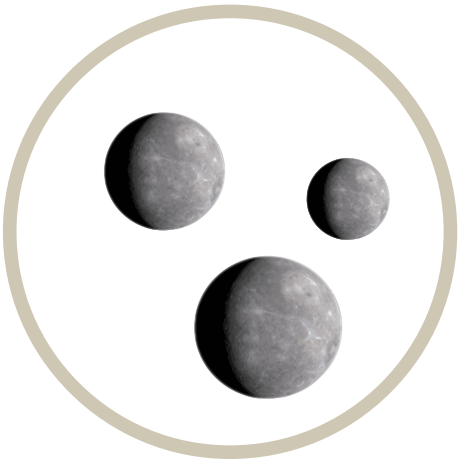

□ + 2 = □

Risolvi le sottrazioni

−

TOLGO

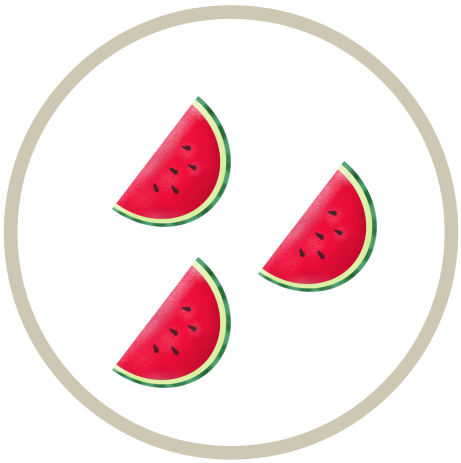

□ - 1 = □

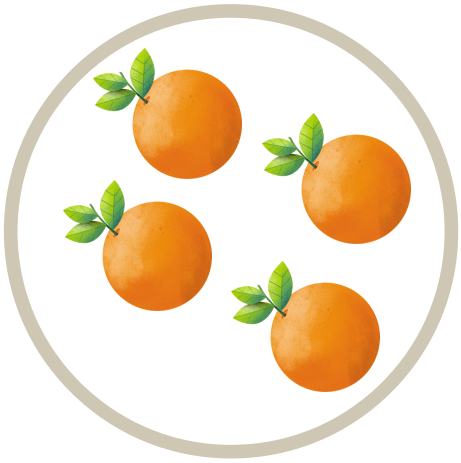

□ - 3 = □

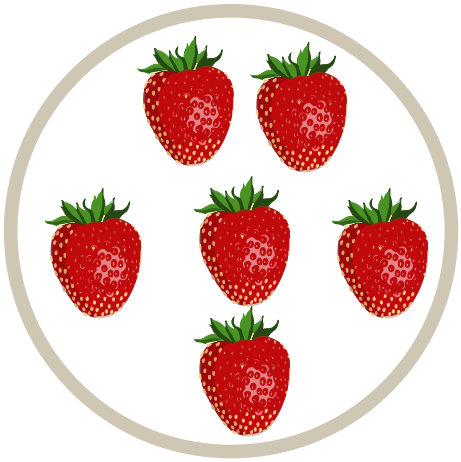

□ - 2 = □

Risolvi le sottrazioni

−

TOLGO

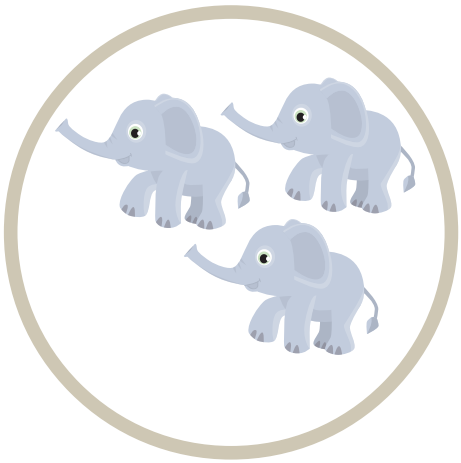

□ - 2 = □

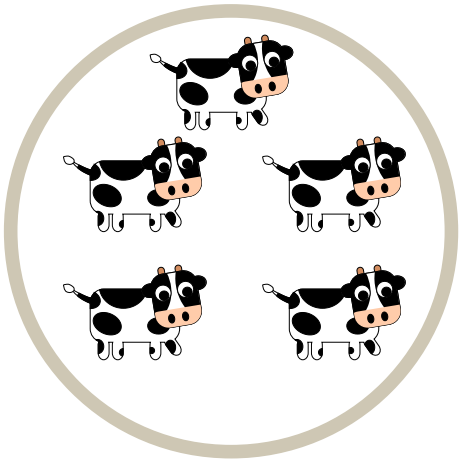

□ - 4 = □

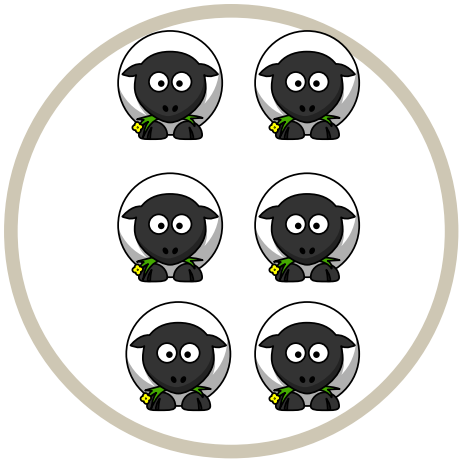

□ - 3 = □

Risolvi le addizioni

+

AGGIUNGO

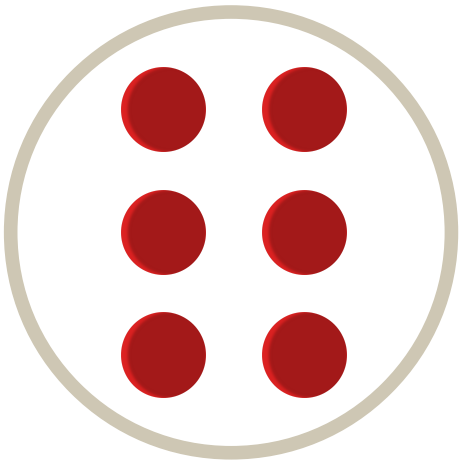

□ + 1 = □

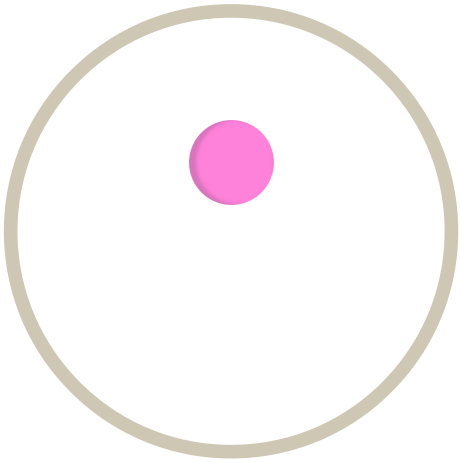

□ + 4 = □

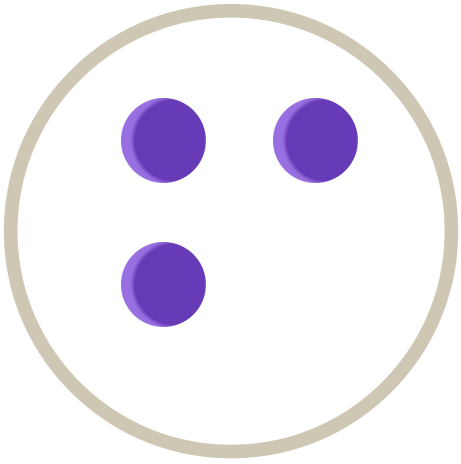

□ + 3 = □

Risolvi le addizioni

+

AGGIUNGO

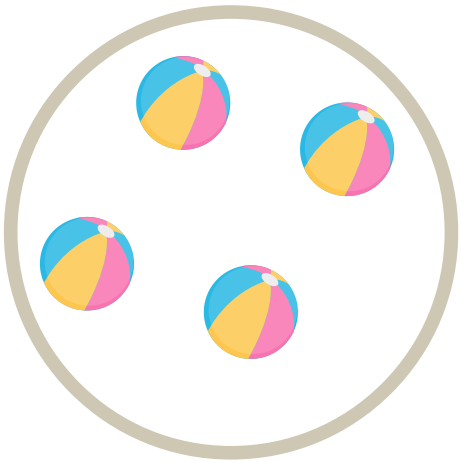

□ + 2 = □

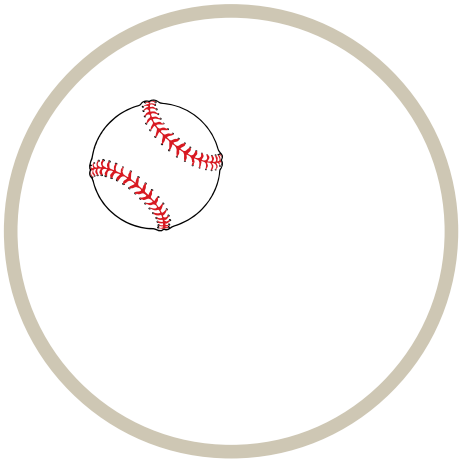

□ + 4 = □

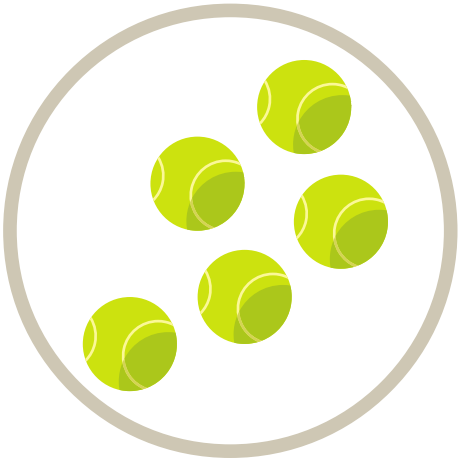

□ + 1 = □

Risolvi le addizioni

+

AGGIUNGO

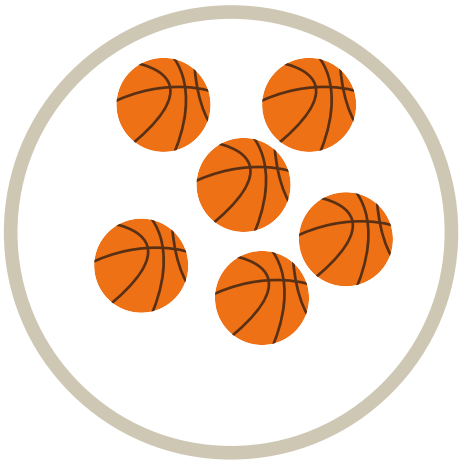

□ + 2 = □

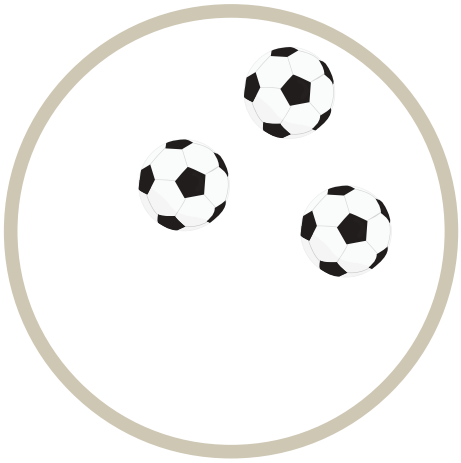

□ + 4 = □

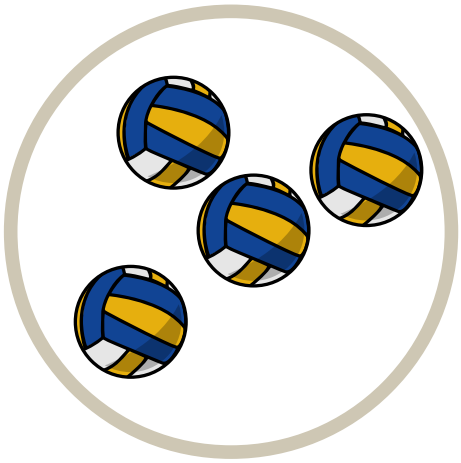

□ + 1 = □

Risolvi le sottrazioni

−

TOLGO

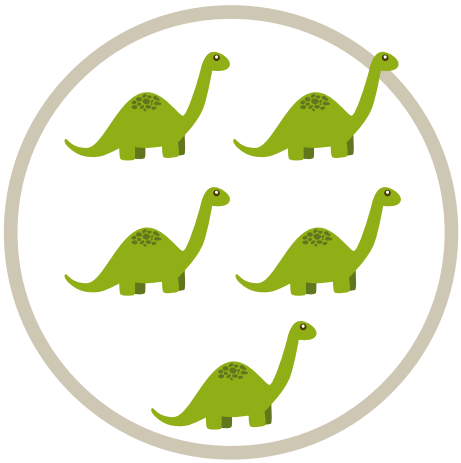

☐ - 4 = ☐

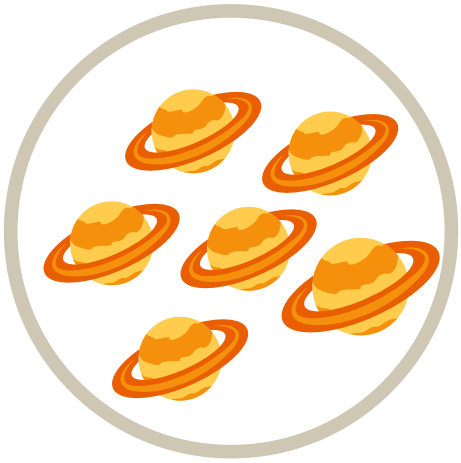

☐ - 3 = ☐

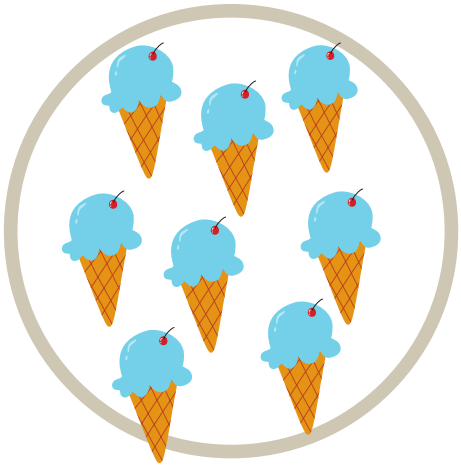

☐ - 5 = ☐

Risolvi le sottrazioni

−

TOLGO

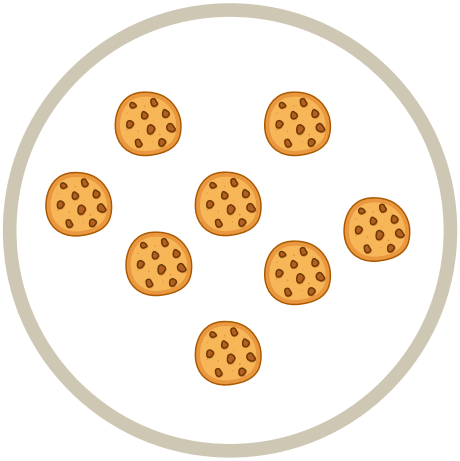

□ - 5 = □

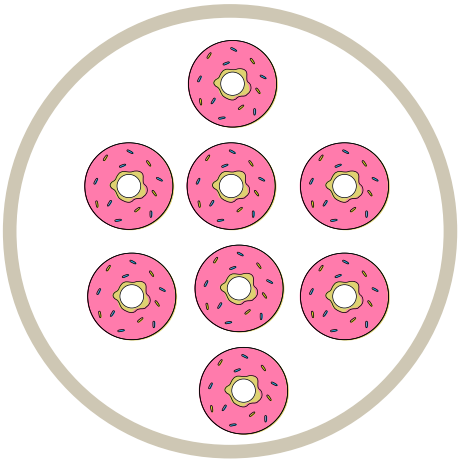

□ - 1 = □

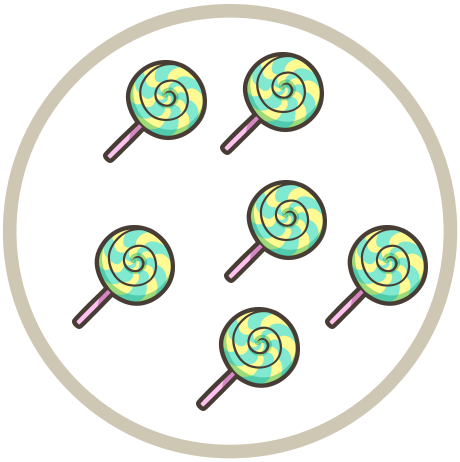

□ - 3 = □

Risolvi le operazioni

− TOLGO

+ AGGIUNGO

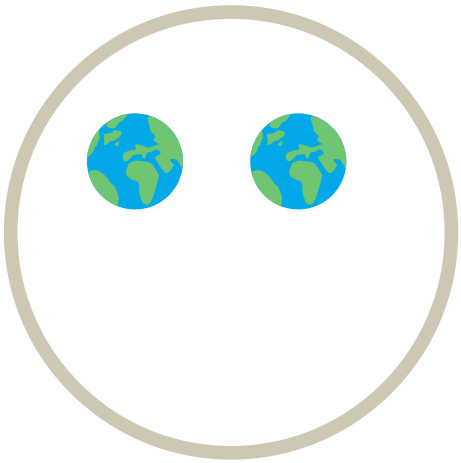

□ + 2 = □

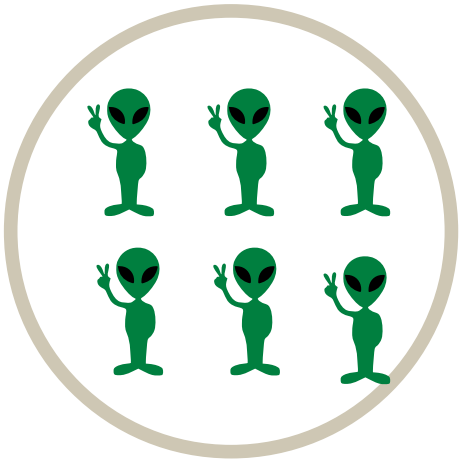

□ - 4 = □

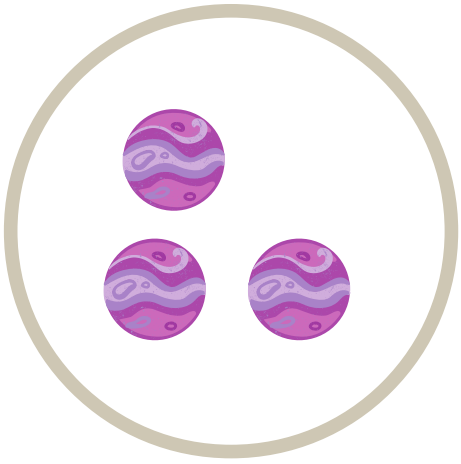

□ + 2 = □

Risolvi le operazioni

− TOLGO

+ AGGIUNGO

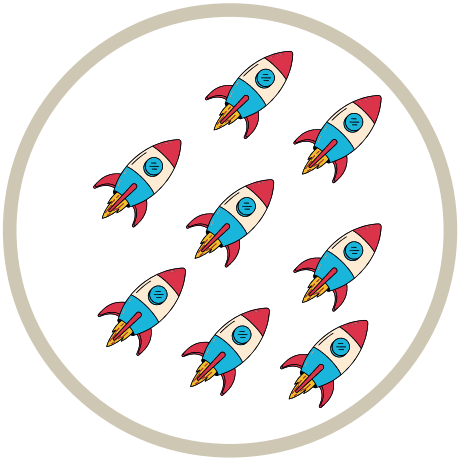

□ - 7 = □

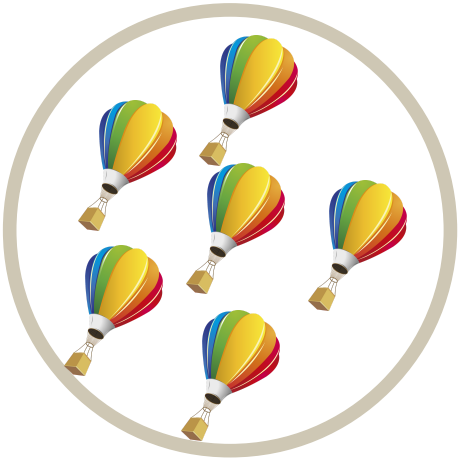

□ - 3 = □

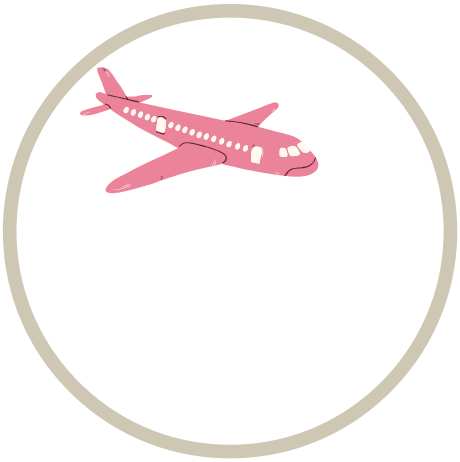

□ + 1 = □

Risolvi le operazioni

− TOLGO

+ AGGIUNGO

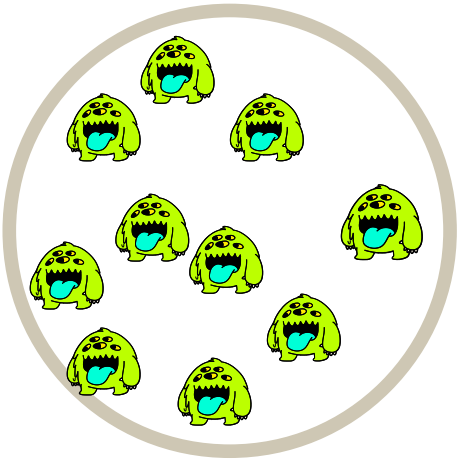

□ - 9 = □

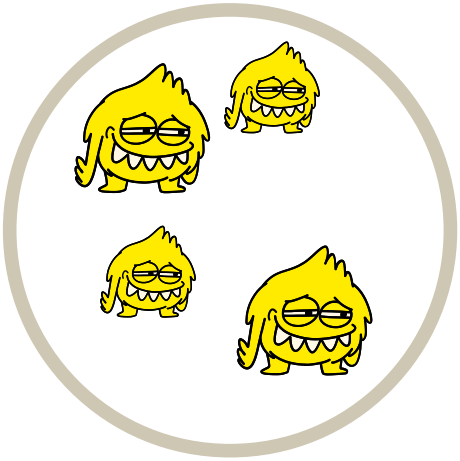

□ + 1 = □

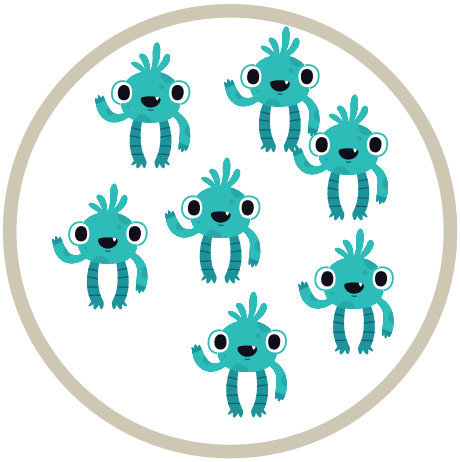

□ - 3 = □

Risolvi le operazioni

− TOLGO

+ AGGIUNGO

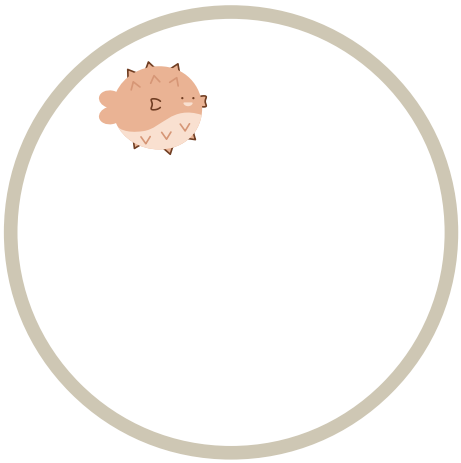

□ + 3 = □

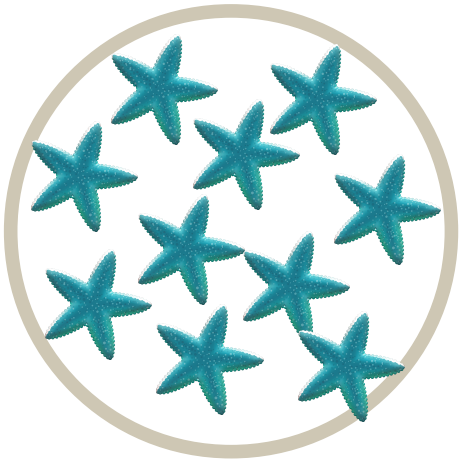

□ - 6 = □

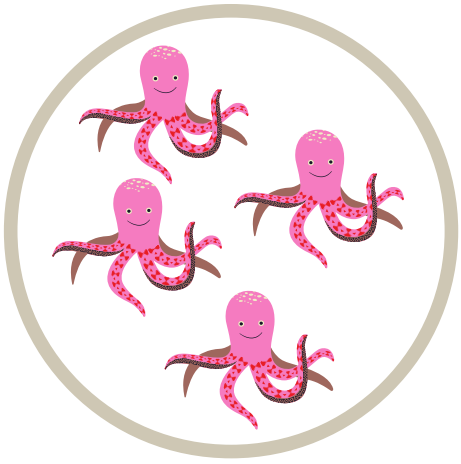

□ - 2 = □

Risolvi le operazioni

− TOLGO

+ AGGIUNGO

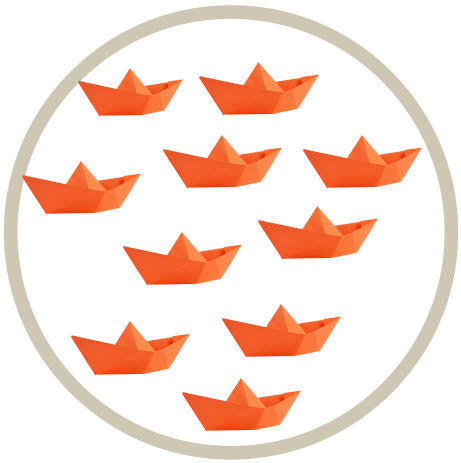

□ - 8 = □

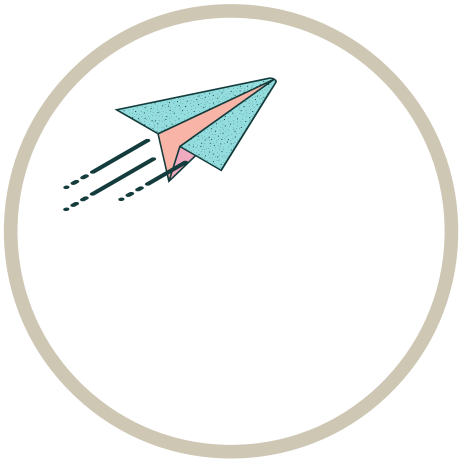

□ + 2 = □

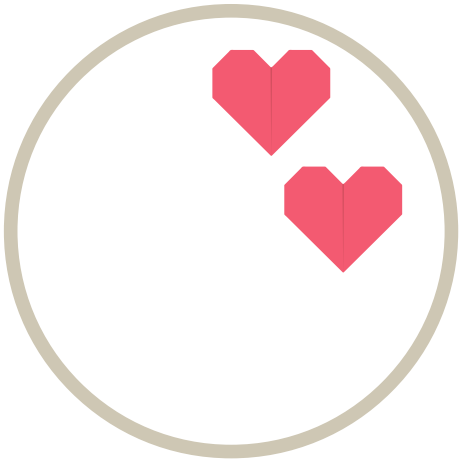

□ + 3 = □

Lab@ PROGETTI EDUCATIVI PER AUTISMO E DISABILITÀ DELLO SVILUPPO

Risolvi le operazioni

− TOLGO

+ AGGIUNGO

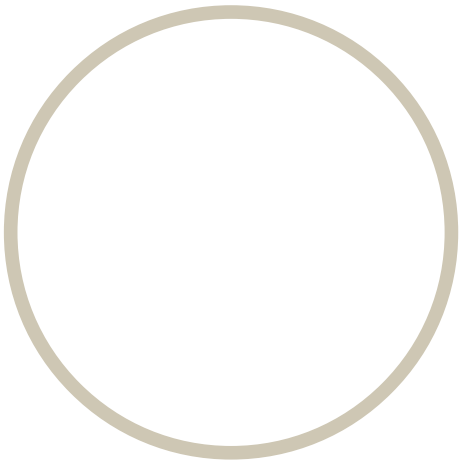

□ + 2 = □

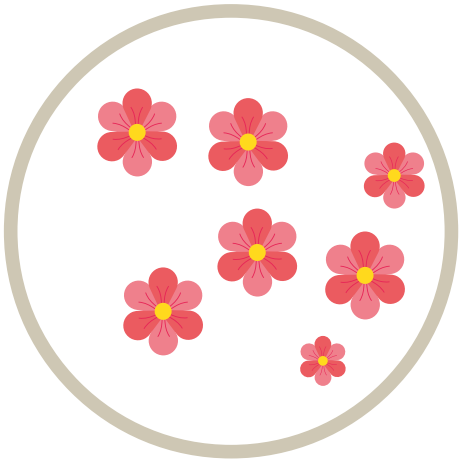

□ - 2 = □

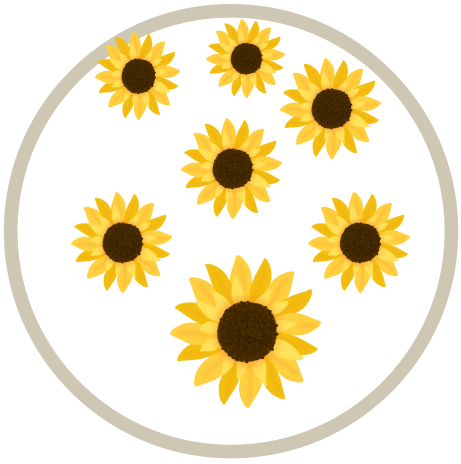

□ - 7 = □