Conta e scrivi i numeri giusti

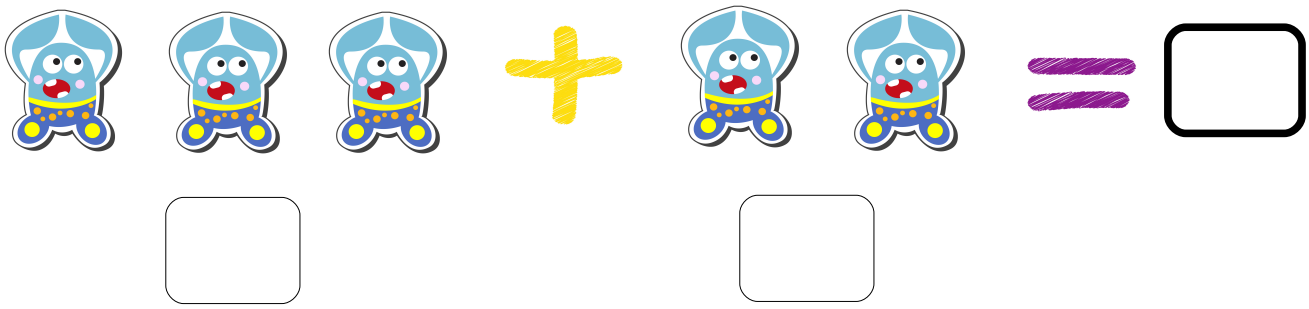

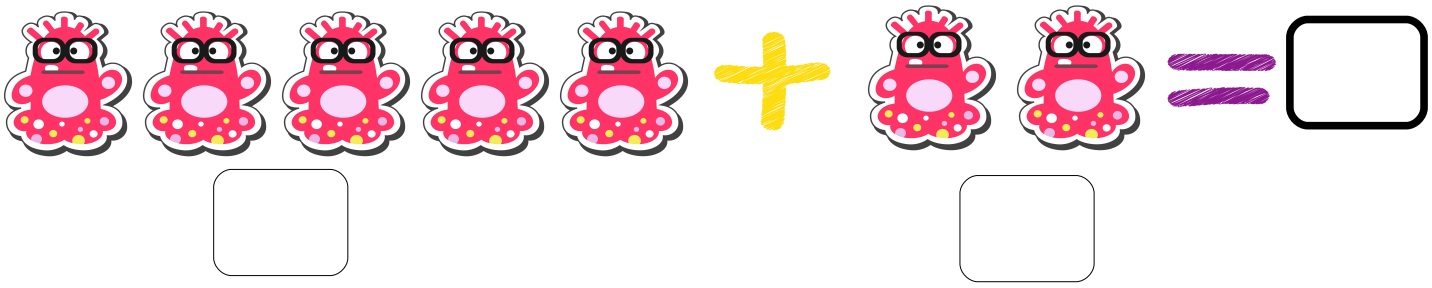

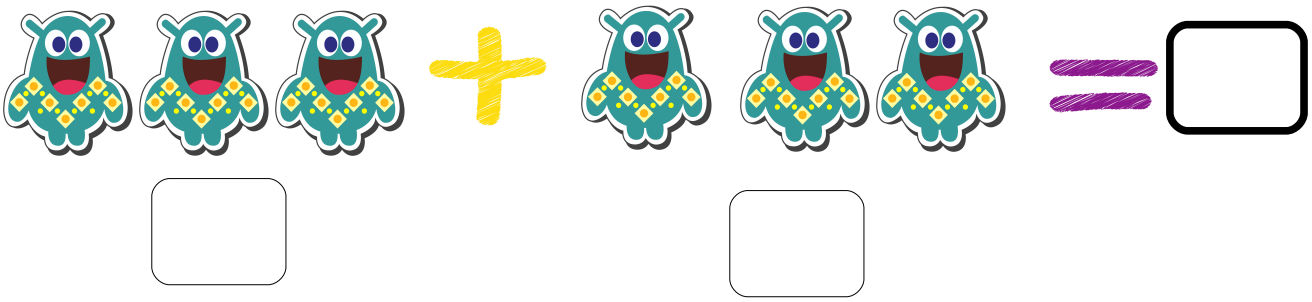

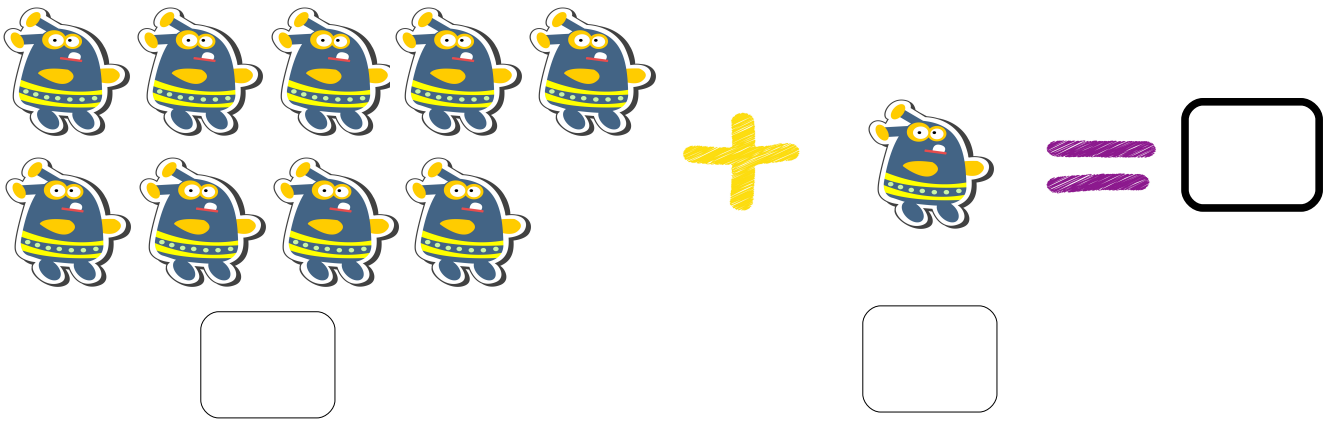

Conta e scrivi i numeri giusti

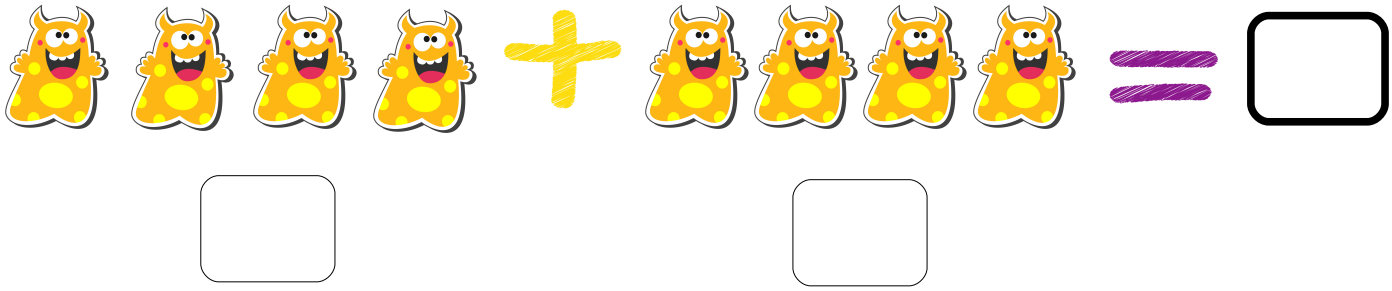

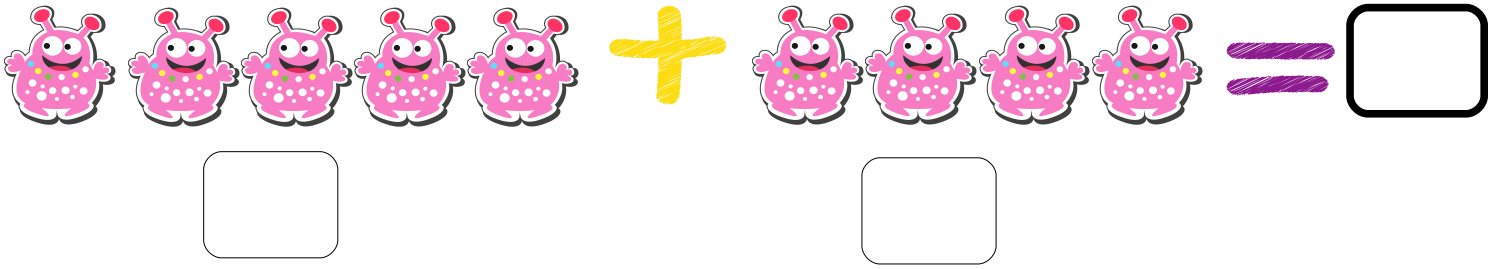

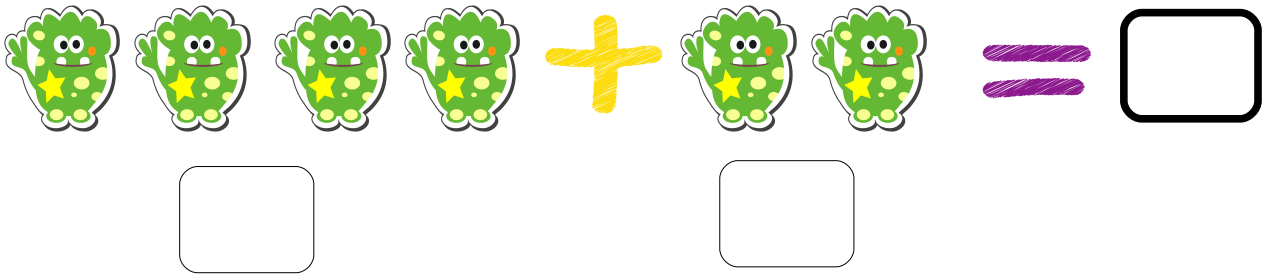

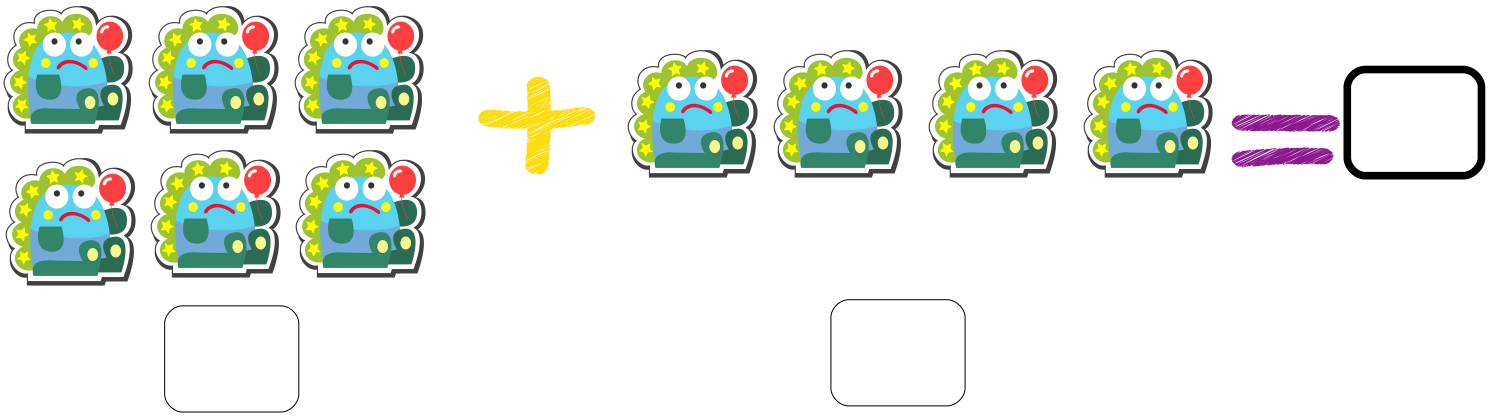

Conta e scrivi i numeri giusti

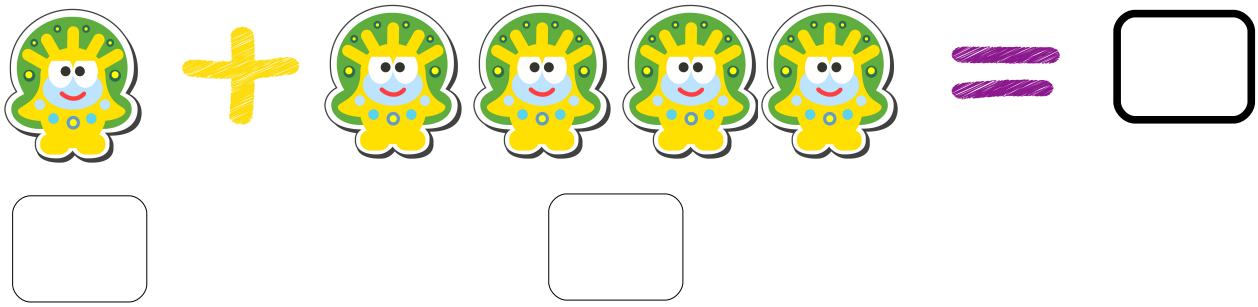

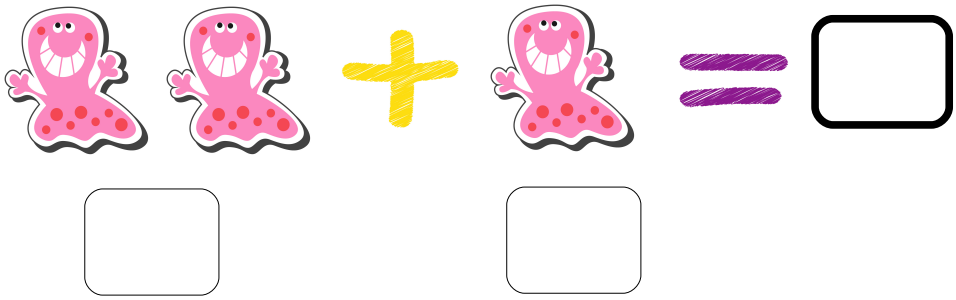

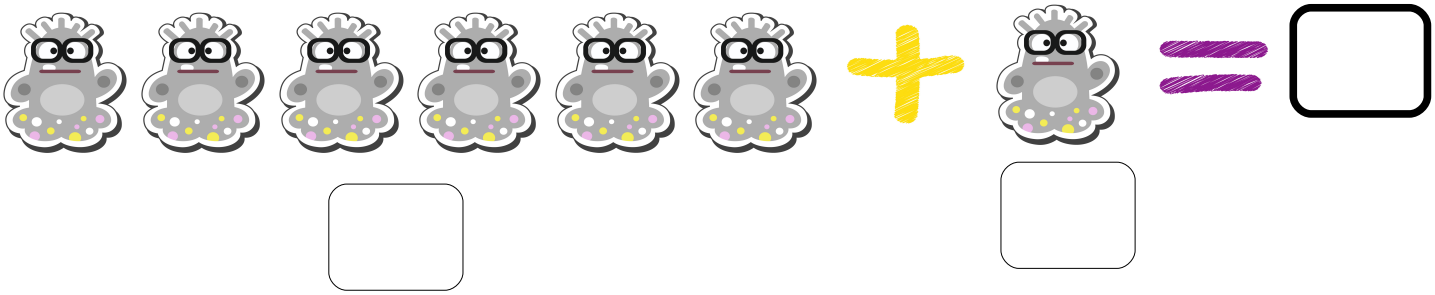

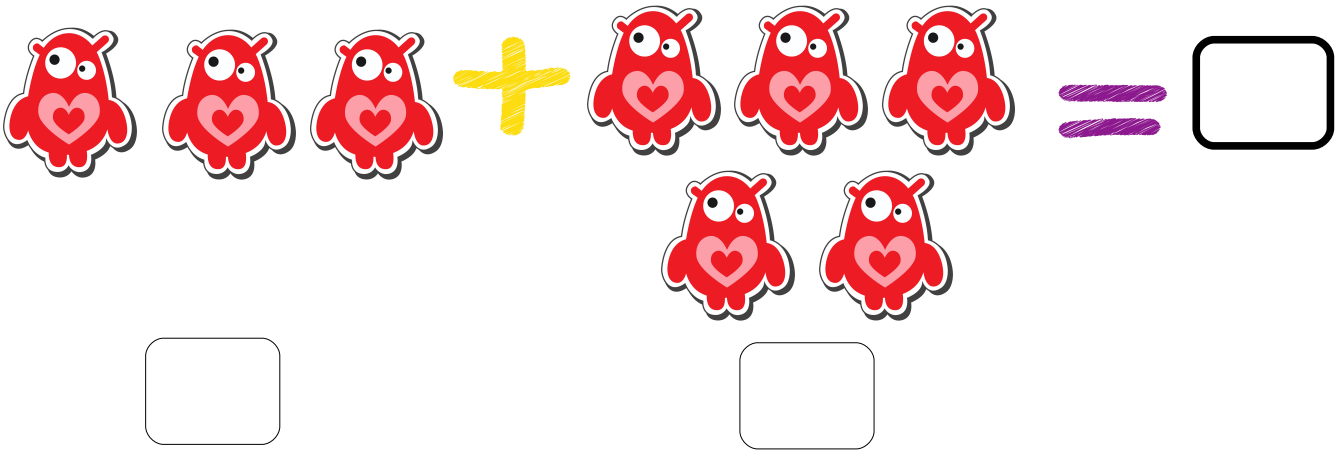

Fai una x sul risultato giusto

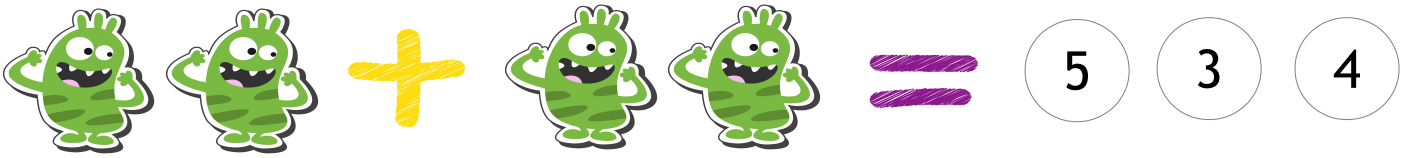

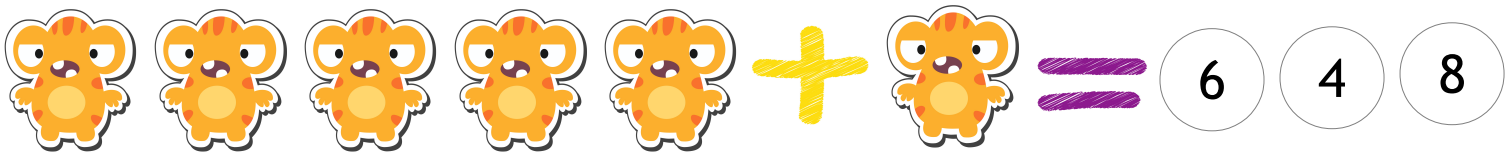

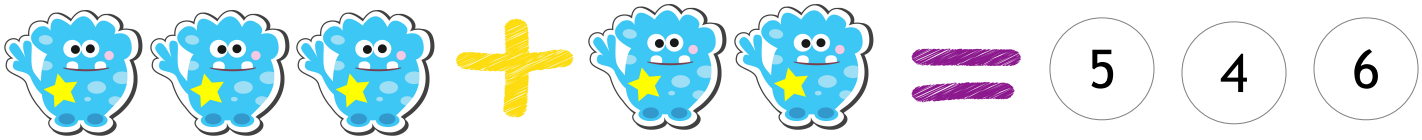

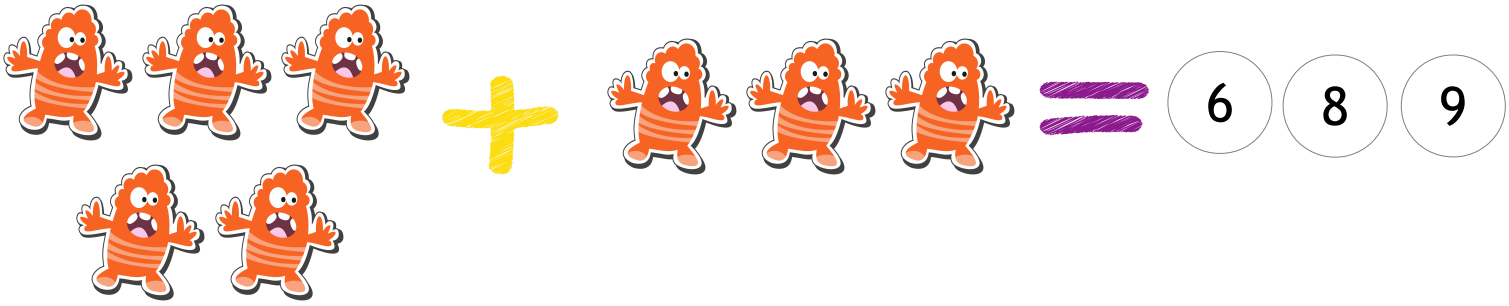

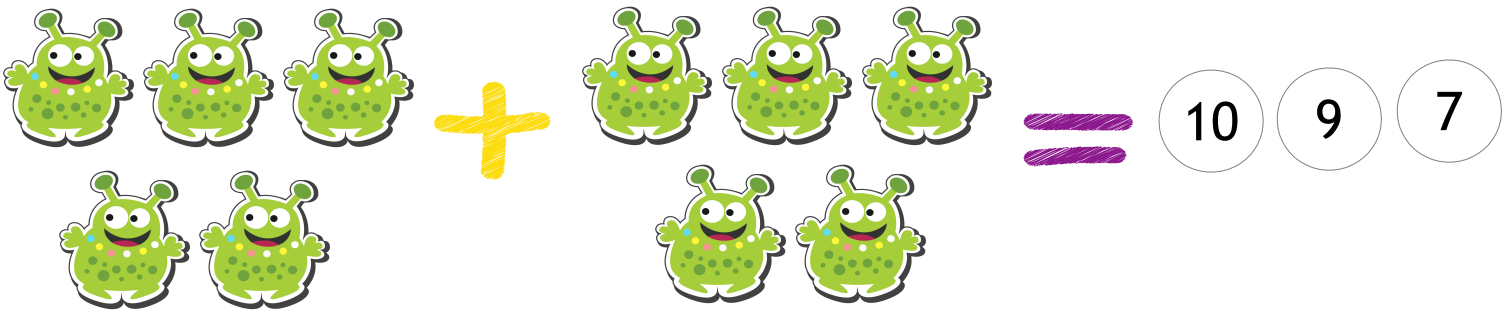

Scrivi il risultato

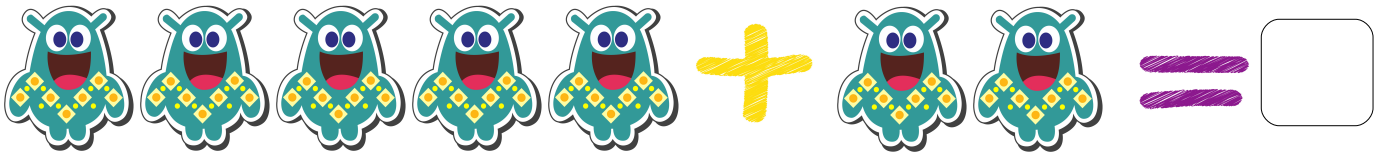

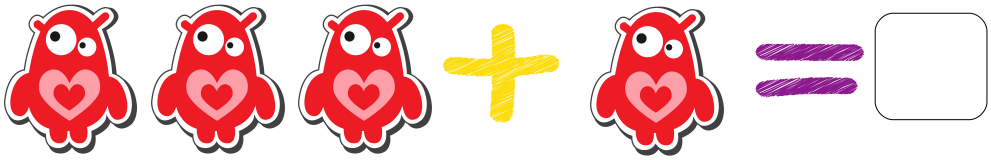

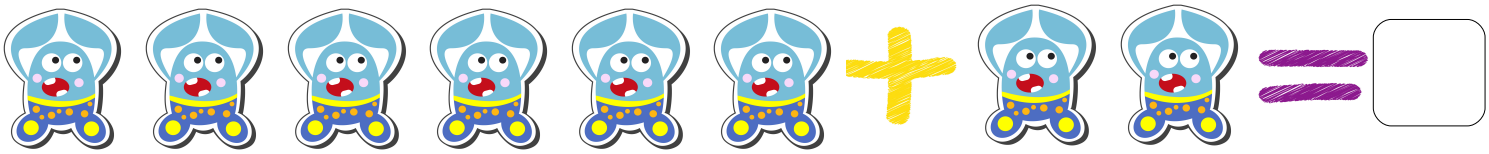

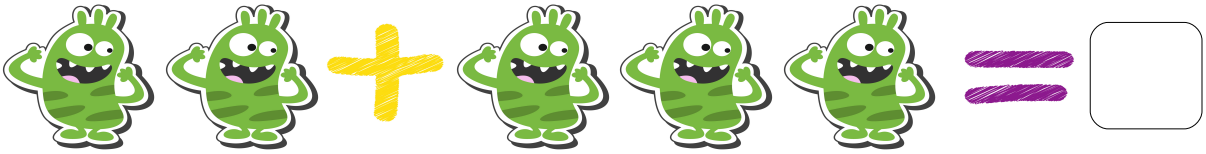

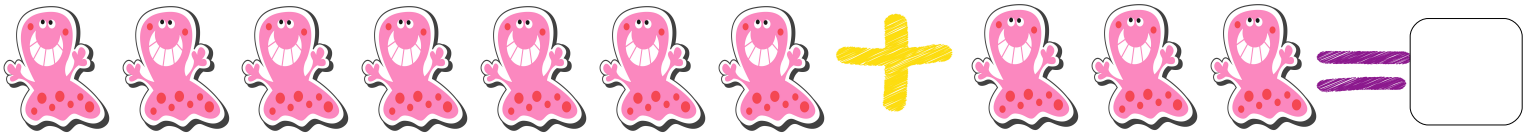

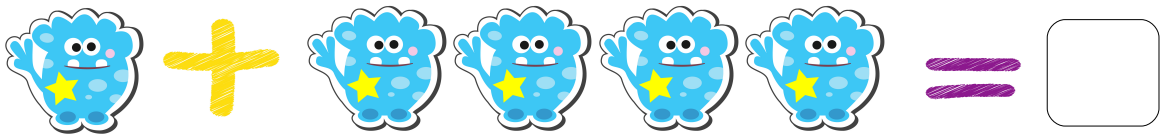